How many animals do you see? Write at least 2 different number bonds to show different ways to break apart the total.

9.

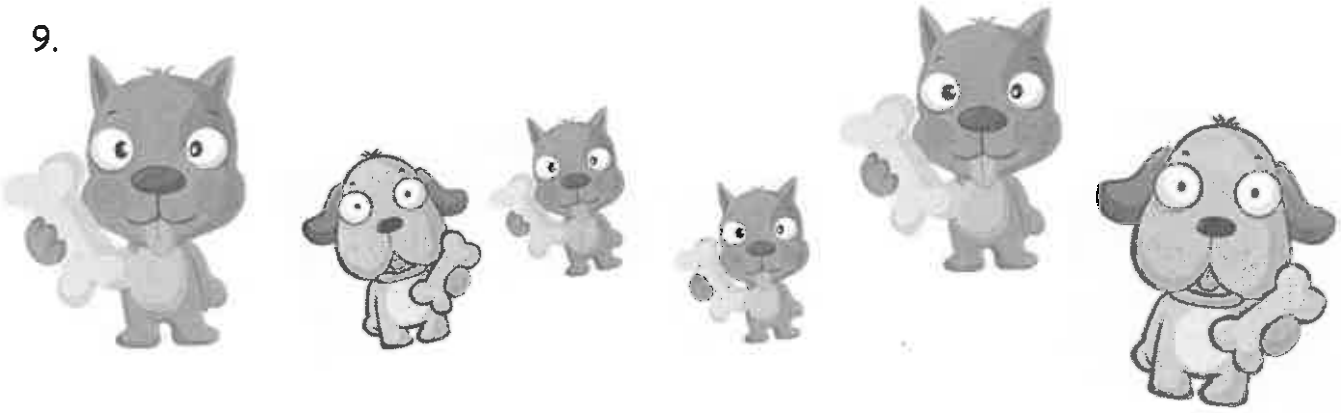

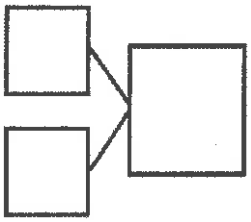

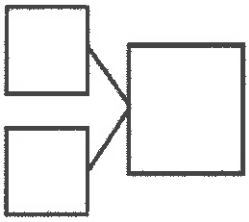

10.

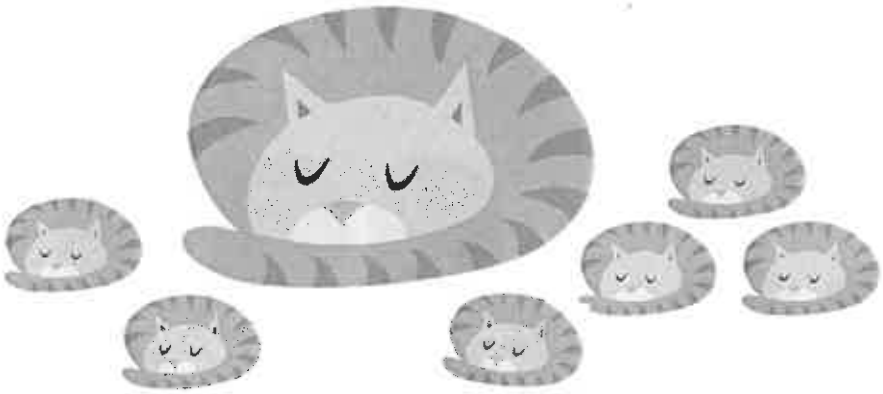

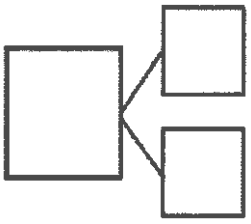

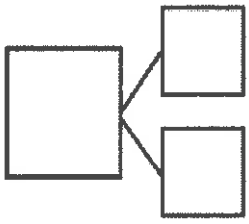

© 2014 Common Core, Inc. Some rights reserved. commoncore.org

This work is licensed under a Creative Commons Attribution-NonCommercial-ShareAlike 3.0 Unported License.